OCR
Oxford Cambridge and RSA

Accredited

AS Level Mathematics B (MEI)

H630/02 Pure Mathematics and Statistics

Sample Question Paper Version 2

Date – Morning/Afternoon

Time allowed: 1 hour 30 minutes

You must have:
- Printed Answer Booklet

You may use:
- a scientific or graphical calculator

INSTRUCTIONS

- Use black ink. HB pencil may be used for graphs and diagrams only.
- Complete the boxes provided on the Printed Answer Booklet with your name, centre number and candidate number.
- Answer **all** the questions.
- **Write your answer to each question in the space provided in the Printed Answer Booklet.** Additional paper may be used if necessary but you must clearly show your candidate number, centre number and question number(s).
- Do **not** write in the bar codes.
- You are permitted to use a scientific or graphical calculator in this paper.
- Final answers should be given to a degree of accuracy appropriate to the context.

INFORMATION

- The total number of marks for this paper is **70**.
- The marks for each question are shown in brackets **[ ]**.
- You are advised that an answer may receive **no marks** unless you show sufficient detail of the working to indicate that a correct method is used. You should communicate your method with correct reasoning.
- The Printed Answer Booklet consists of **12** pages. The Question Paper consists of **12** pages.

Specimen

Formulae AS level Mathematics B (MEI) (H630)

Binomial series

$$(a+b)^n = a^n + {}^n\mathrm{C}_1\, a^{n-1}b + {}^n\mathrm{C}_2\, a^{n-2}b^2 + \ \dots\ + {}^n\mathrm{C}_r\, a^{n-r}b^r + \ \dots\ + b^n \qquad (n \in \mathbb{N}),$$

where ${}^n\mathrm{C}_r = {}_n\mathrm{C}_r = \binom{n}{r} = \dfrac{n!}{r!(n-r)!}$

$$(1+x)^n = 1 + nx + \frac{n(n-1)}{2!}x^2 + \ \dots\ + \frac{n(n-1)\dots(n-r+1)}{r!}x^r + \ \dots \qquad \left(|x| < 1,\ \ n \in \mathbb{R}\right)$$

Differentiation from first principles

$$\mathrm{f}'(x) = \lim_{h \to 0} \frac{\mathrm{f}(x+h) - \mathrm{f}(x)}{h}$$

Sample variance

$$s^2 = \frac{1}{n-1} S_{xx} \text{ where } S_{xx} = \sum (x_i - \bar{x})^2 = \sum x_i^2 - \frac{\left(\sum x_i\right)^2}{n} = \sum x_i^2 - n\bar{x}^2$$

Standard deviation, $s = \sqrt{\text{variance}}$

The binomial distribution

If $X \sim \mathrm{B}(n,\ p)$ then $P(X = r) = {}^n\mathrm{C}_r p^r q^{n-r}$ where $q = 1 - p$

Mean of X is np

Kinematics

Motion in a straight line

$v = u + at$

$s = ut + \frac{1}{2}at^2$

$s = \frac{1}{2}(u+v)t$

$v^2 = u^2 + 2as$

$s = vt - \frac{1}{2}at^2$

Specimen

Answer **all** the questions

1 Find $\int \left(x^2 + \frac{1}{x^2} \right) \mathrm{d}x$. **[3]**

2 **(a)** Express $2\log_3 x + \log_3 a$ as a single logarithm. **[1]**

(b) Given that $2\log_3 x + \log_3 a = 2$, express x in terms of a. **[3]**

3 Show that the area of the region bounded by the curve $y = 3x^{-\frac{3}{2}}$, the lines $x = 1$, $x = 3$ and the x-axis is $6 - 2\sqrt{3}$. **[5]**

Specimen

4 There are four human blood groups; these are called O, A, B and AB. Each person has one of these blood groups. The table below shows the distribution of blood groups in a large country.

Blood group	**Proportion of population**
O	49%
A	38%
B	10%
AB	3%

Two people are selected at random from this country.

(a) Find the probability that at least one of these two people has blood group O. **[2]**

(b) Find the probability that each of these two people has a different blood group. **[3]**

5 A triangular field has sides of length 100 m, 120 m and 135 m.

(a) Find the area of the field. **[5]**

(b) Explain why it would not be reasonable to expect your answer in **(a)** to be accurate to the nearest square metre. **[1]**

Specimen

6

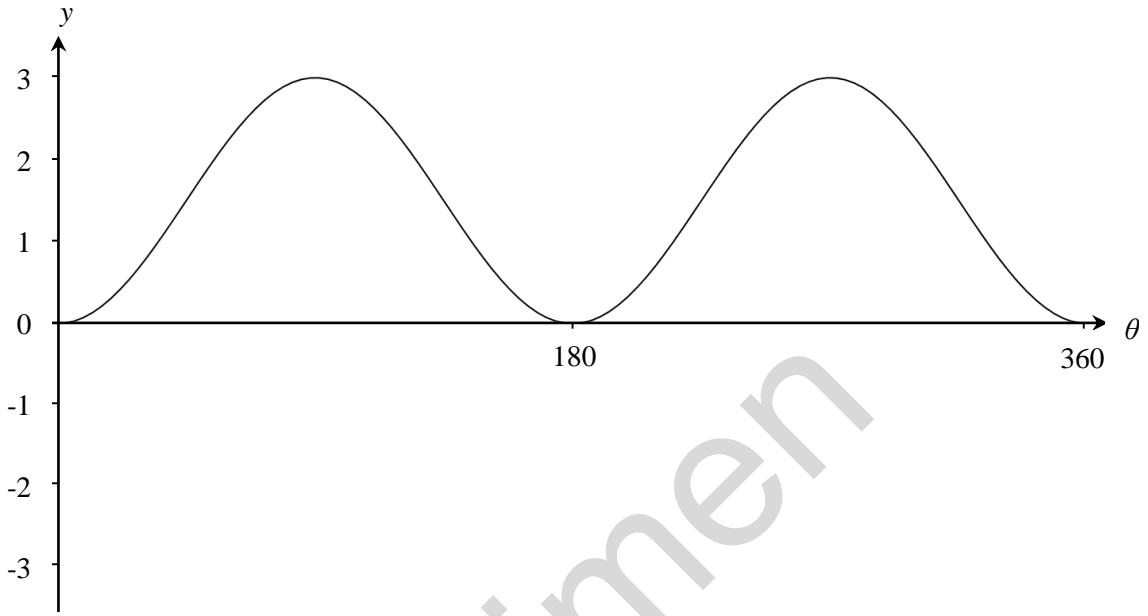

Fig. 6

(a) The graph of $y = 3\sin^2\theta$ for $0° \le \theta \le 360°$ is shown in **Fig. 6**.
On the copy of **Fig. 6** in the Printed Answer Booklet, sketch the graph of $y = 2\cos\theta$ for $0° \le \theta \le 360°$. **[2]**

(b) **In this question you must show detailed reasoning.**

Determine the values of θ, $0° \le \theta \le 360°$, for which the two graphs cross. **[6]**

Specimen

7 A farmer has 200 apple trees. She is investigating the masses of the crops of apples from individual trees. She decides to select a sample of these trees and find the mass of the crop for each tree.

(a) Explain how she can select a random sample of 10 different trees from the 200 trees. **[2]**

The masses of the crops from the 10 trees, measured in kg, are recorded as follows.

23.5 27.4 26.2 29.0 25.1 27.4 26.2 28.3 38.1 24.9

(b) For these data find

- the mean,
- the sample standard deviation. **[2]**

(c) Show that there is one outlier at the upper end of the data. How should the farmer decide whether to use this outlier in any further analysis of the data? **[3]**

Specimen

8 In an experiment, the temperature of a hot liquid is measured every minute.
The difference between the temperature of the hot liquid and room temperature is D °C at time t minutes.

Fig. 8 shows the experimental data.

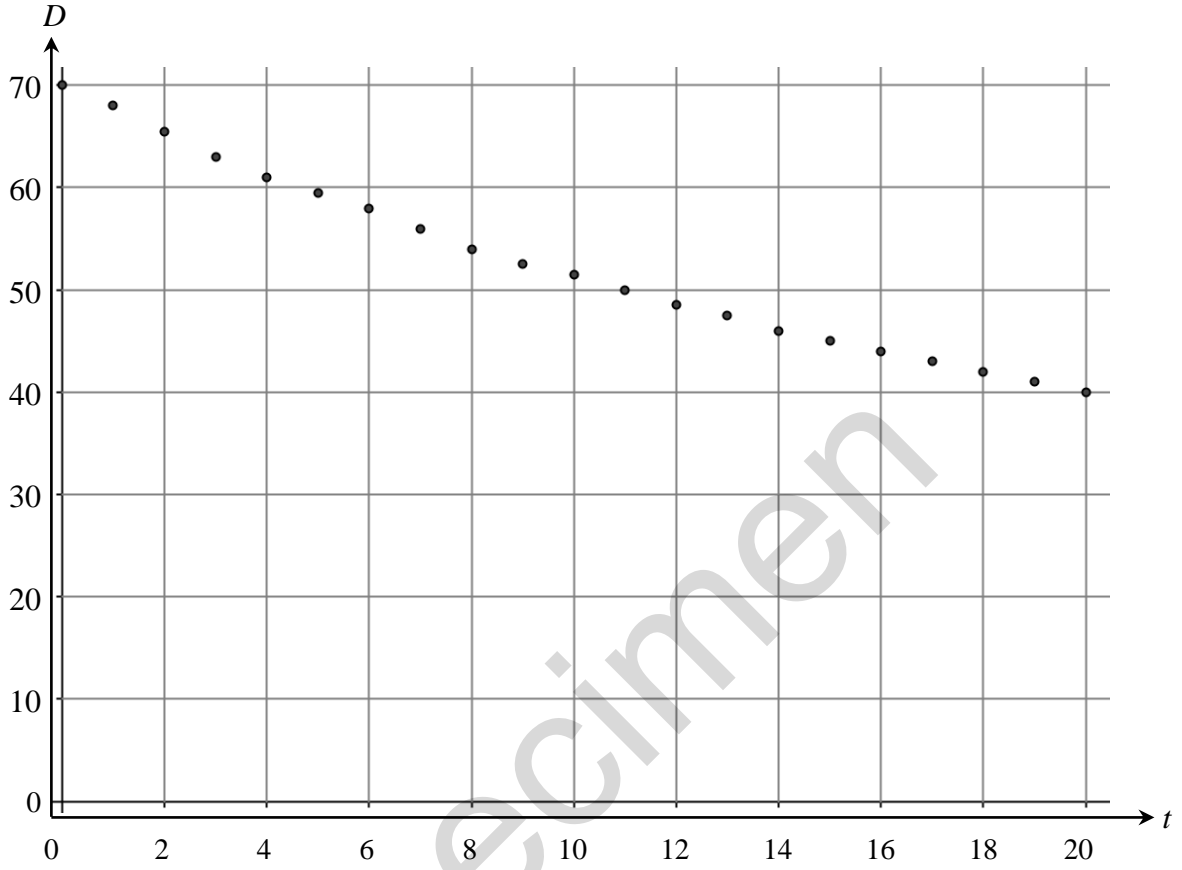

Fig. 8

Specimen

It is thought that the model $D = 70e^{-0.03t}$ might fit the data.

(a) Write down the derivative of $e^{-0.03t}$. **[1]**

(b) Explain how you know that $70e^{-0.03t}$ is a decreasing function of t. **[1]**

(c) Calculate the value of $70e^{-0.03t}$ when

(i) $t = 0$, **[1]**

(ii) $t = 20$. **[1]**

(d) Using your answers to parts **(b)** and **(c)**, discuss how well the model $D = 70e^{-0.03t}$ fits the data. **[3]**

9

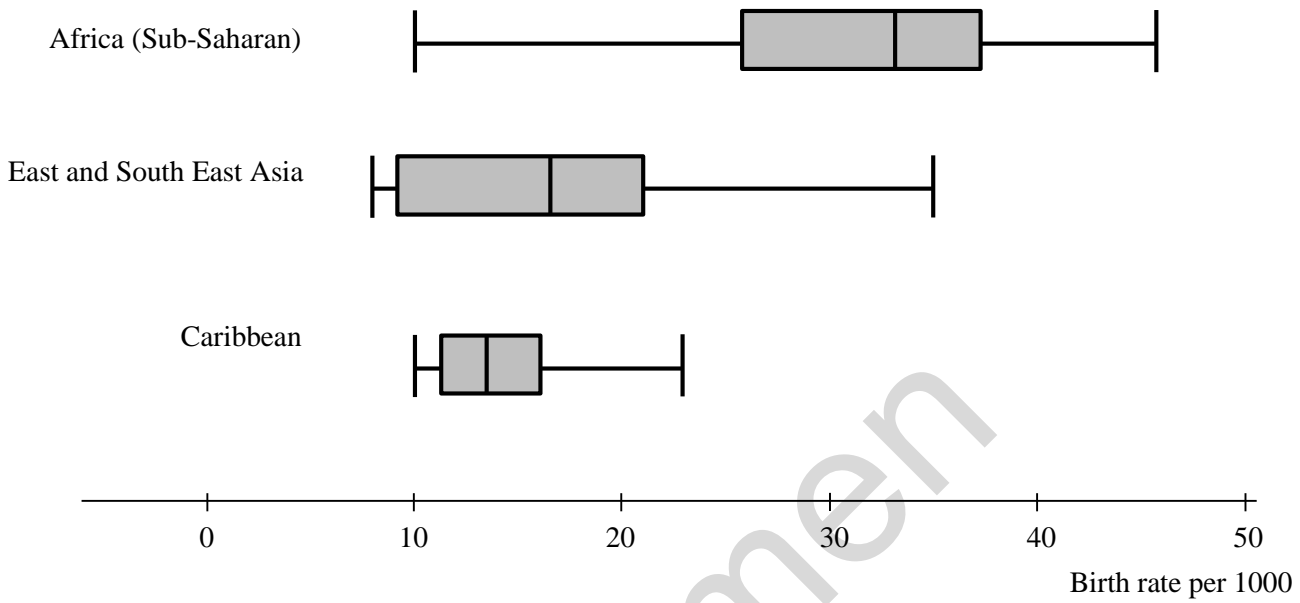

Fig. 9.1

Fig. 9.1 shows box and whisker diagrams which summarise the birth rates per 1000 people for all the countries in three of the regions as given in the pre-release data set.
The diagrams were drawn as part of an investigation comparing birth rates in different regions of the world.

(a) Discuss the distributions of birth rates in these regions of the world.
Make three different statements. You should refer to **both** information from the box and whisker diagrams **and** your knowledge of the large data set. **[3]**

(b) The birth rates for all the countries in Australasia are shown below.

Country	**Birth rate per 1000**
Australia	12.19
New Zealand	13.4
Papua New Guinea	24.89

(i) Explain why the calculation below is not a correct method for finding the birth rate per 1000 for Australasia as a whole.

$$\frac{12.19+13.4+24.89}{3} \approx 16.83$$ **[1]**

(ii) Without doing any calculations, explain whether the birth rate per 1000 for Australasia as a whole is higher or lower than 16.83. **[1]**

Specimen

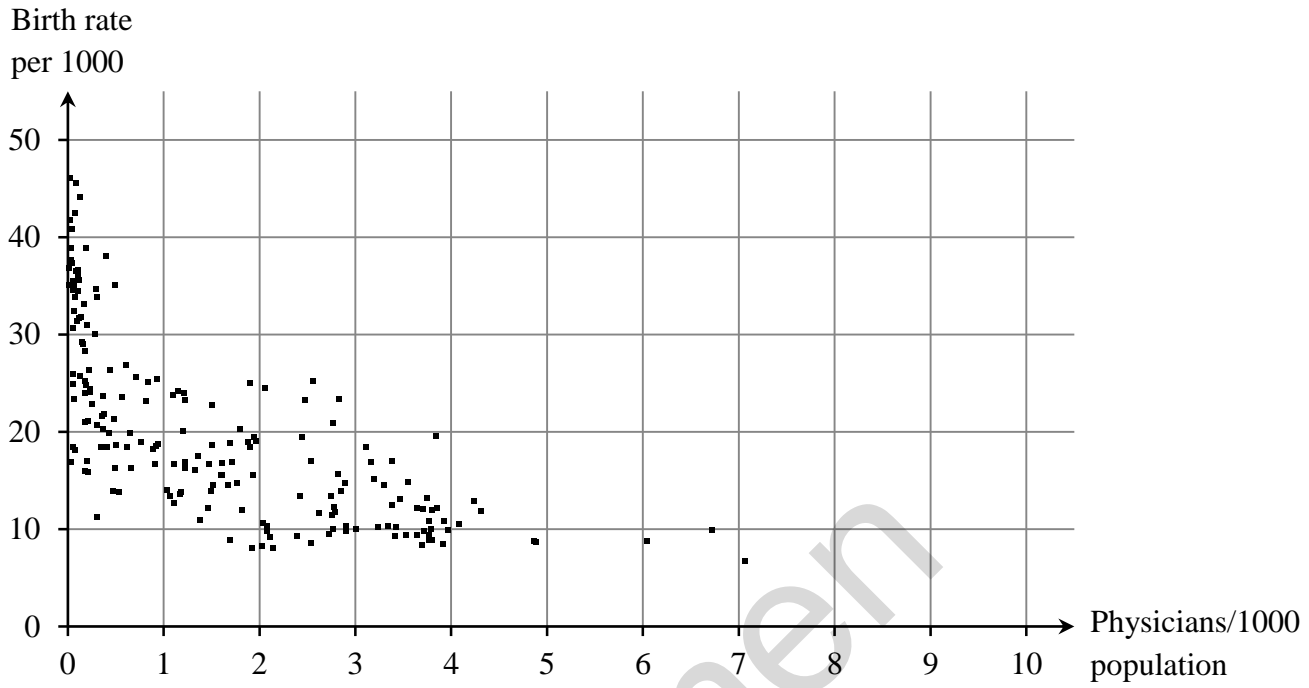

Fig. 9.2

The scatter diagram in **Fig. 9.2** shows birth rate per 1000 and physicians/1000 population for all the countries in the pre-release data set.

(c) Describe the correlation in the scatter diagram. **[1]**

(d) Discuss briefly whether the scatter diagram shows that high birth rates would be reduced by increasing the number of physicians in a country. **[1]**

Specimen

10 A company operates trains. The company claims that 92% of its trains arrive on time.
You should assume that in a random sample of trains, they arrive on time independently of each other.

(a) Assuming that 92% of the company's trains arrive on time, find the probability that in a random sample of 30 trains operated by this company

(i) exactly 28 trains arrive on time, **[2]**

(ii) more than 27 trains arrive on time. **[2]**

A journalist believes that the percentage of trains operated by this company which arrive on time is lower than 92%.

(b) To investigate the journalist's belief a hypothesis test will be carried out at the 1% significance level. A random sample of 18 trains is selected.
For this hypothesis test,

- state the hypotheses,
- find the critical region. **[5]**

Specimen

11

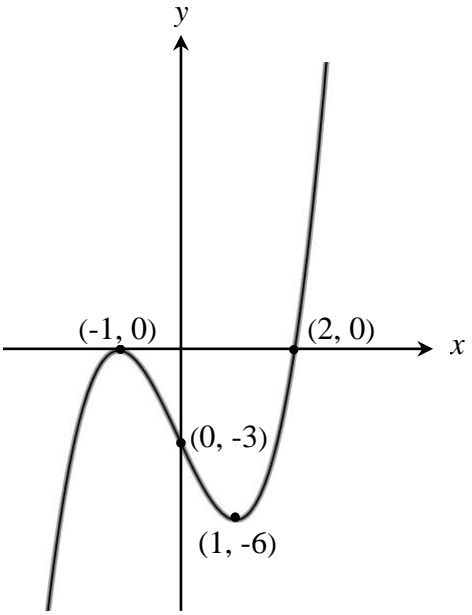

Fig. 11

In this question you must show detailed reasoning.

Fig. 11 shows the curve $y = \mathrm{f}(x)$, where $\mathrm{f}(x)$ is a cubic function. **Fig. 11** also shows the coordinates of the turning points and the points of intersection with the axes.

Show that the tangent to $y = \mathrm{f}(x)$ at $x = t$ is parallel to the tangent to $y = \mathrm{f}(x)$ at $x = -t$ for all values of t. **[6]**

Specimen

12 Given that $\arcsin x = \arccos y$, prove that $x^2 + y^2 = 1$. [Hint: Let $\arcsin x = \theta$] **[3]**

END OF QUESTION PAPER

Specimen

Copyright Information:

Qu 9: Central Intelligence Agency, The World Factbook 2013-14. Washington, DC, 2013 . https://www.cia.gov/library/publications/the-world-factbook/index.html

OCR is committed to seeking permission to reproduce all third-party content that it uses in the assessment materials. OCR has attempted to identify and contact all copyright holders whose work is used in this paper. To avoid the issue of disclosure of answer-related information to candidates, all copyright acknowledgements are reproduced in the OCR Copyright Acknowledgements booklet. This is produced for each series of examinations and is freely available to download from our public website (www.ocr.org.uk) after the live examination series.

If OCR has unwittingly failed to correctly acknowledge or clear any third-party content in this assessment material, OCR will be happy to correct its mistake at the earliest possible opportunity.

For queries or further information please contact the Copyright Team, The Triangle Building, Shaftesbury Road, Cambridge, CB2 8EA

OCR is part of the Cambridge Assessment Group; Cambridge Assessment is the brand name of University of Cambridge Local Examinations Syndicate (UCLES), which is itself a department of the University of Cambridge.