Find more past papers and worked solutions at BrightLondonTutors.com

DULWICH COLLEGE
FOUNDED 1619

YEAR 7 ENTRANCE AND SCHOLARSHIP EXAMINATION

Specimen Paper D

Time allowed for this paper: 1 hour

Instructions

- Attempt all the questions.
- Calculators must not be used.
- Show all your working on this paper.
- There are 100 marks available in total for this test.
- You must not write in the squares on the bottom right of each page.
- The marks available for each part of a question are given in square brackets.

Find more past papers and worked solutions at BrightLondonTutors.com

Calculate:

1. $828 + 191$

Answer:_____ [2]

2. $637 - 473$

Answer:_____ [2]

3. 391×7

Answer:_____ [2]

4. $602 \div 7$

Answer:_____ [2]

Page total:

5. 4.6 – 3.55

Answer:_____ [2]

---

6. Fill in the missing numbers from these sequences:

(a) 29, 37, 45, _____, 61, _____

(b) 31, 28.5, 26, _____, _____, 18.5

[4]

---

7. Circle the multiples of 8:

16	4	24	6
2	1	8	30

[2]

Page total:

8. (a) Round 1517 to the nearest 100.

Answer:_____ [1]

(b) Round 8885 to the nearest 10.

Answer:_____ [1]

---

9. Subtract $7 + (3 \times 11)$ from $(7 + 3) \times 11$.

Answer: _____ [3]

---

10. Circle which of the following has a different value from the others:

$3 - 7 - 4$ $\quad$ $(3 - 7) - 4$ $\quad$ $3 - (7 - 4)$ $\quad$ $((3 - 7) - 4)$

[2]

Page total:

11. (a) Circle the fraction which has a different value from the others:

$\frac{6}{9}$ $\frac{2}{3}$ $\frac{18}{27}$ $\frac{7}{10}$

[2]

(b) Circle the smallest of the following fractions:

$\frac{1}{4}$ $\frac{1}{5}$ $\frac{5}{16}$ $\frac{1}{3}$

[2]

(c) Circle the largest of the following fractions:

$\frac{2}{3}$ $\frac{7}{9}$ $\frac{17}{27}$ $\frac{1}{2}$

[2]

Page total:

Find more past papers and worked solutions at BrightLondonTutors.com

12.

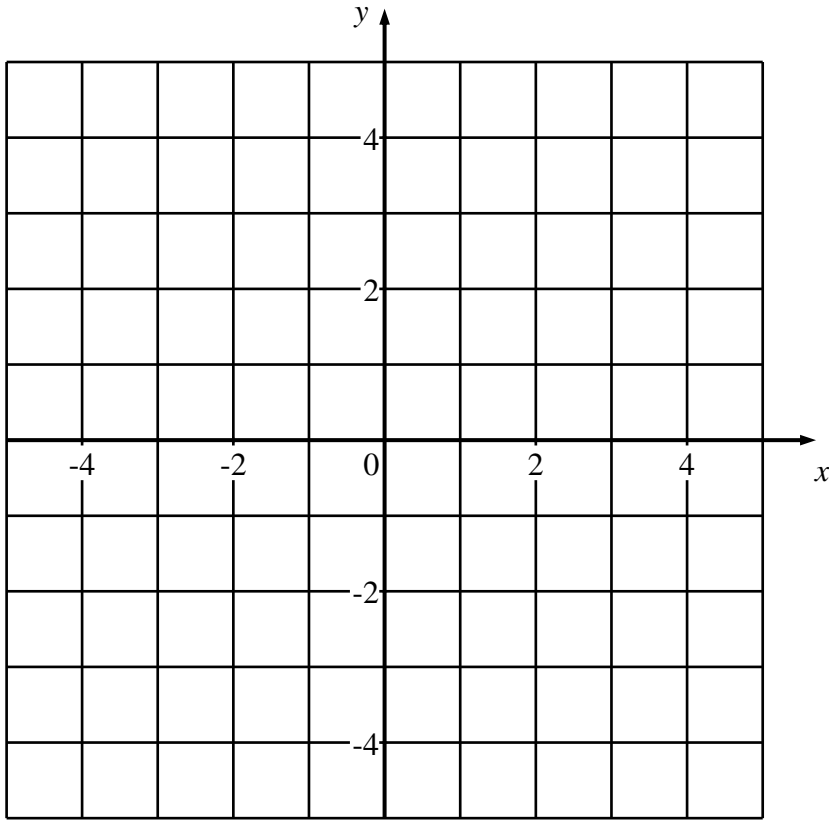

(a) Mark the points A(–2, 0), B(2, 0) and C(0, –3) on the axes below, labelling each point clearly.

[3]

(b) The y co-ordinate of point D is 4 and ABCD is a kite. Write down the x co-ordinate of D.

Answer: _____ [1]

(c) The point E is such that ABCE is a rhombus. Write down the co-ordinates of the point E.

Answer: E is at (____ , ____) [2]

Page total:

13.

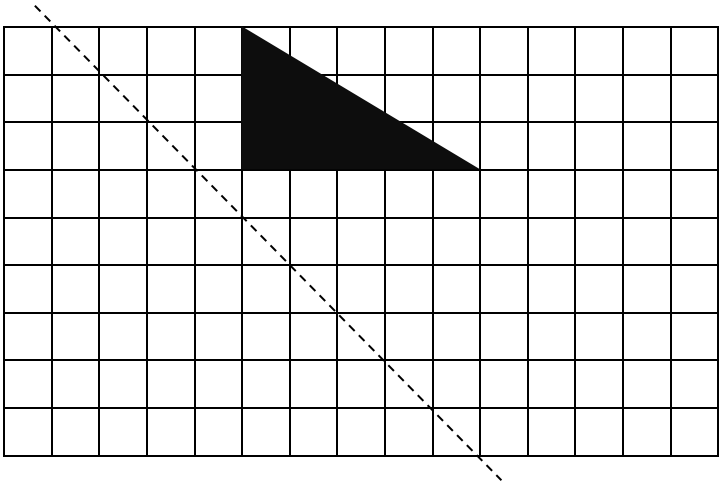

(a) Draw the reflection of this triangle in the mirror line shown.

Mirror line

[2]

(b) If the side of each square on the grid represents 1 metre, work out the area of the triangle, giving the units of your answer.

Answer: _____ units:_____ [3]

(c) Work out the fraction of the total area of the grid the original triangle covers.

Answer: _____ [3]

---

14. Circle which of the following numbers are square numbers:

9 55 81 13 21

[2]

Page total:

15. (a) Write $\frac{6}{25}$ as a decimal.

Answer: _____ [2]

(b) Calculate $0.35 + \frac{3}{5} + \frac{1}{4}$, leaving your answer as a decimal.

Answer: _____ [3]

---

16. A sleeper train leaves London at 10:17 pm and reaches Edinburgh at 5:44 am.

(a) Calculate out how long the journey takes in hours and minutes.

Answer: _____ hours _____ minutes [2]

(b) An aeroplane takes 7 hours to travel from London to New York at a constant speed. The distance from London to New York is approximately 5600 kilometres. Calculate the approximate speed of the aeroplane in kilometres per hour.

Answer: _____ kilometres per hour [3]

Page total:

17.

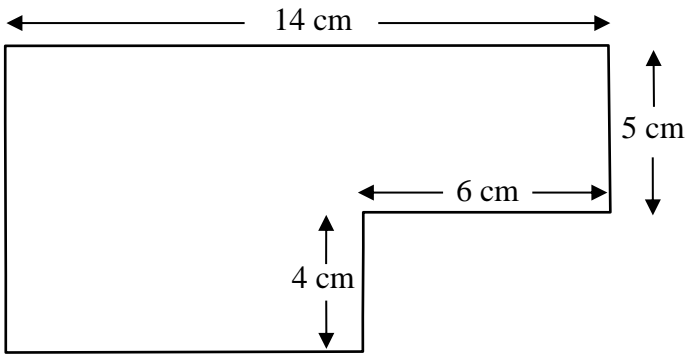

Work out the area and perimeter of this shape.

Note: all angles are right angles.

Answer: Area = _____ cm^2 [3]

Answer: Perimeter = _____ cm [3]

Page total:

Find more past papers and worked solutions at BrightLondonTutors.com

18. The table and bar chart below are to show the number of points scored by a rugby team over the first six matches of a season.

Match	A	B	C	D	E	F
Number of points scored	25			9	23	30

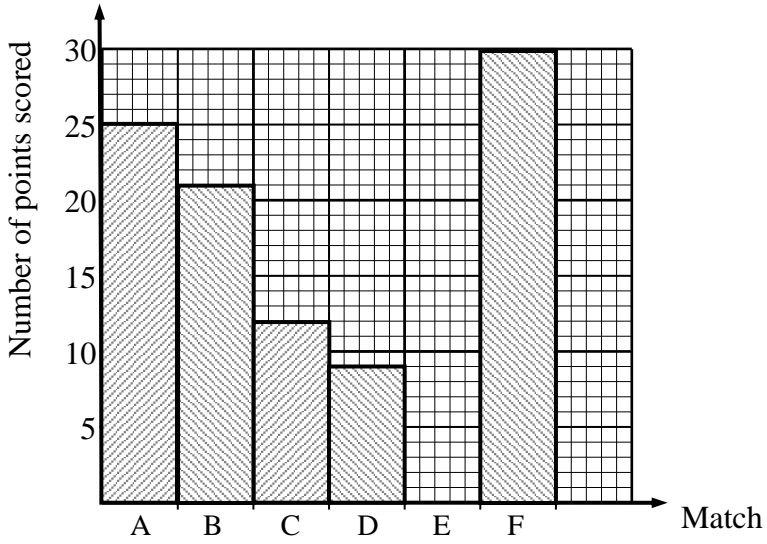

(a) Use the information in the table and the bar chart to complete the missing entries for **Matches B and C** in the table and the bar for **Match E** on the chart.

[3]

(b) Calculate the range of the different numbers of points scored by the team across the six matches.

Answer: _____ points [2]

(c) Calculate the mean (average) number of points scored by the team per match.

Answer: _____ points [2]

Page total:

19.

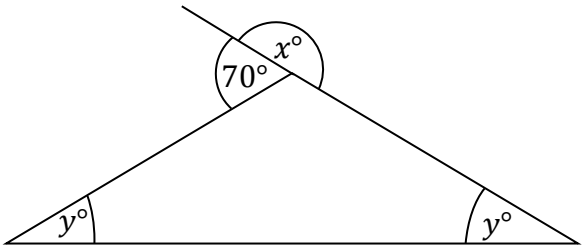

The diagram shows a triangle and a line. The two angles marked $y°$ are equal.

(a) Write down the value of x.

Answer: $x =$ _____ [1]

(b) Work out the value of y.

Answer: $y =$ _____ [2]

---

20. Twelve balls labelled 1, 2, 3, 4, 5, 6, 7, 8, 9, 10, 11 and 12 are placed in a bag and one ball is chosen at random.

(a) Circle which of the following is more likely:

The ball shows a multiple of 3	The ball shows an even number

[1]

(b) Explain your answer clearly:

_____

_____

_____

_____

_____ [2]

_____

Page total:

Find more past papers and worked solutions at BrightLondonTutors.com

21.

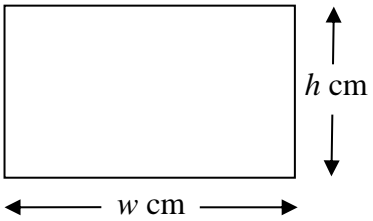

A rectangle has width w cm and height h cm.

(a) Write down a formula for the perimeter of the rectangle in terms of w and h.

Answer: _____ cm [2]

(b) The area of the rectangle is 55 cm^2 and both w and h are prime numbers. Calculate the perimeter of the rectangle.

Answer: _____ cm [3]

---

22. The mean (average) of seven numbers is 12. An eighth number is included and the mean decreases to 11. Find the number which was included.

Answer: _____ [3]

Page total:

23. Towers of blocks are made such that the number showing on each block above the bottom row is found by multiplying the numbers in the two blocks on which it stands.

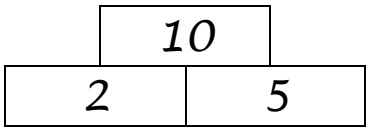

For example:

as $10 = 2 \times 5$.

(a) Fill in the missing numbers in the following:

(i)

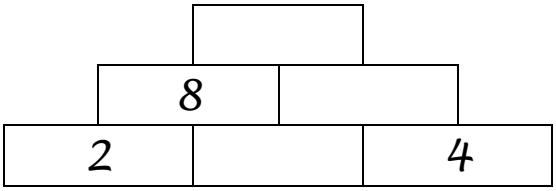

[3]

(ii)

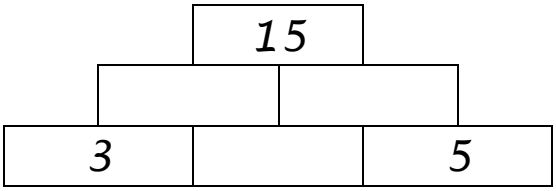

[3]

(b) A tower with five rows is made and the bottom row is:

2	2	0	2	2

Write down the number which will appear at the top of this tower.

Answer: _____ [2]

Page total:

24. A children's toy game consists of 16 square buttons, some of which are black, and some white. When a button is pressed, that square and the squares immediately above it, below it and to its left and right change from being black to white and vice versa.

For example:

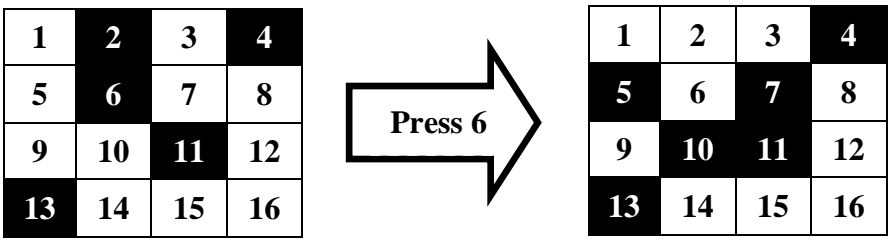

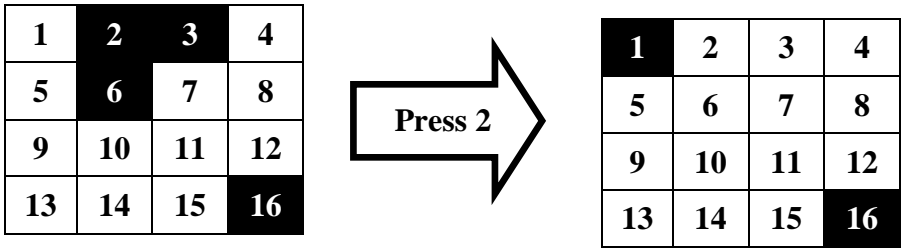

(a)

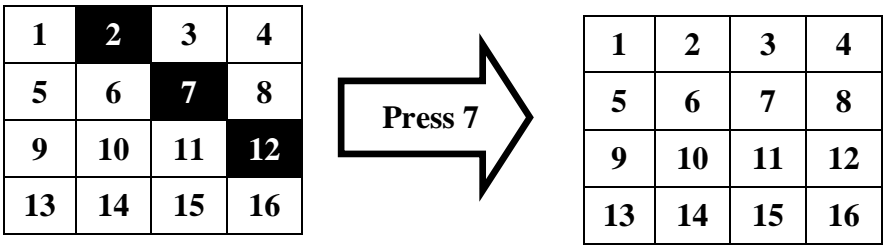

Show the effect of pressing button 7 by shading squares on the pattern below:

[2]

(b)

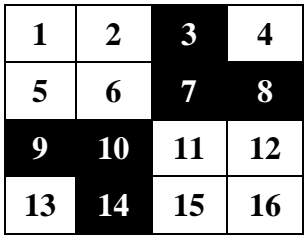

The object of the game is to make all the squares white. Which **two** buttons could you press from the following position to win the game?

Answer: _____ and _____ [2]

Page total:

25. The symbols ■, □, ♠, ♣, ♥, ♦, ☼, and ○ each represent different prime numbers less than 20 and the following statements are true:

$$\square \times \spadesuit = 15$$
$$\square \times \heartsuit = 35$$

Write down the value of:

(a) □

Answer: _____ [1]

(b) ♠ + ♥

Answer: _____ [1]

The following statements are also true:

$$\bigcirc \times \bigcirc = 121$$
$$\heartsuit \times \bigcirc \times \clubsuit = 1001$$

Write down the value of:

(c) ○

Answer: _____ [1]

(d) ♣

Answer: _____ [1]

(e) ■ + ♦ + ☼

Answer: _____ [2]

Page total:

Find more past papers and worked solutions at BrightLondonTutors.com

End of the Examination

If you have time, go back and check your answers and make sure that you have shown all of your working.